Meaning of multiplication

Grade 2 Multiplication Worksheet

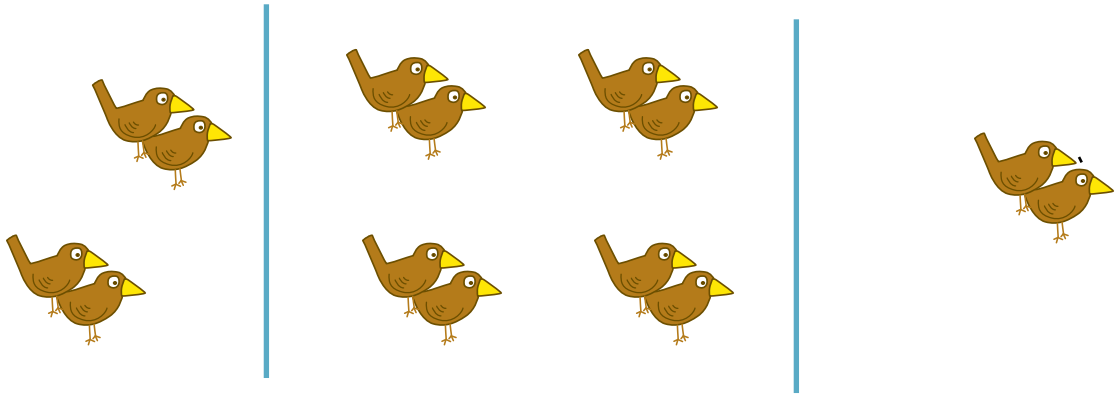

Circle the group of objects that match the equation:

$$2 \times 2 = 4$$

How many birds are in that group? ___

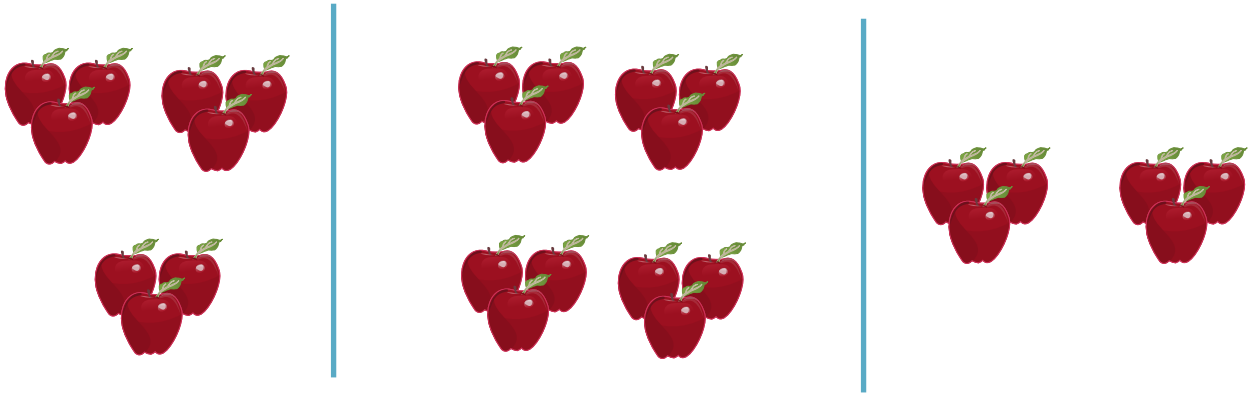

$$4 \times 3 = 12$$

How many apples are in that group? ___

Meaning of multiplication

Grade 2 Multiplication Worksheet

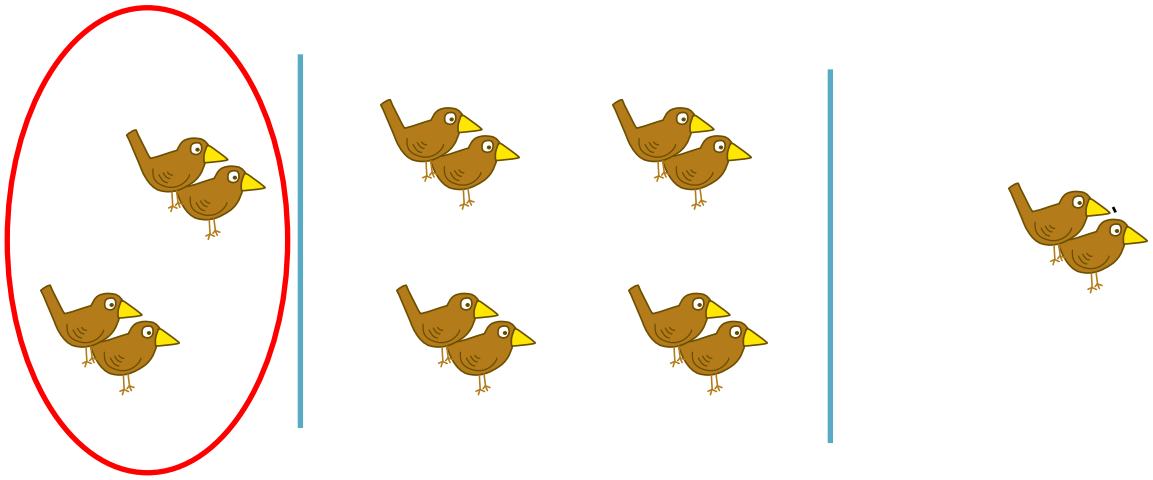

Circle the group of objects that match the equation:

$$2 \times 2 = 4$$

How many birds are in that group? 4

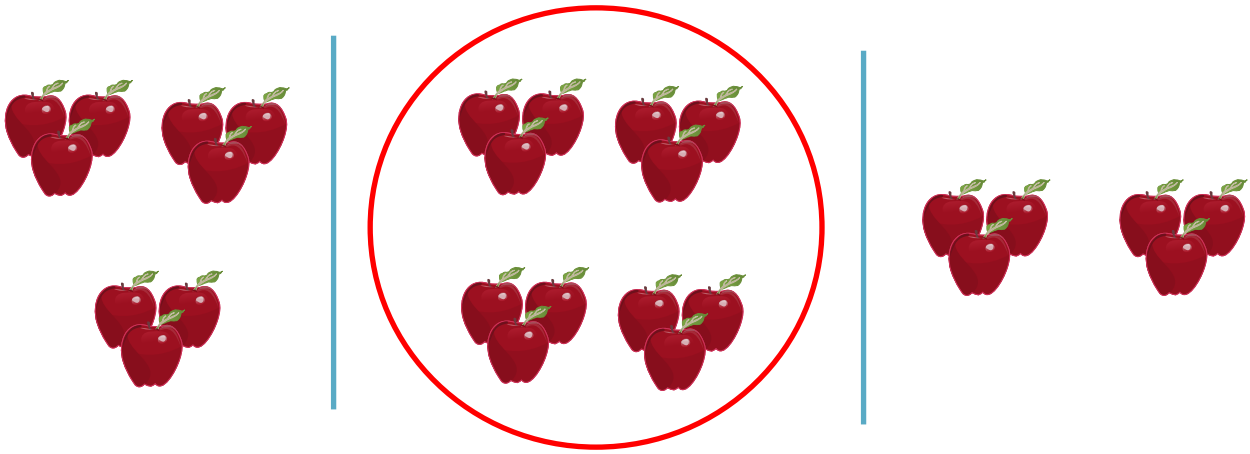

$$4 \times 3 = 12$$

How many apples are in that group? 12